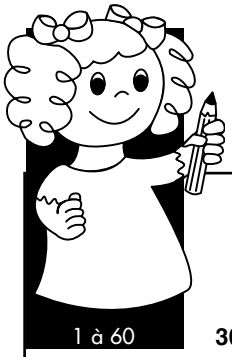

Qui profite bien de ses vacances ?

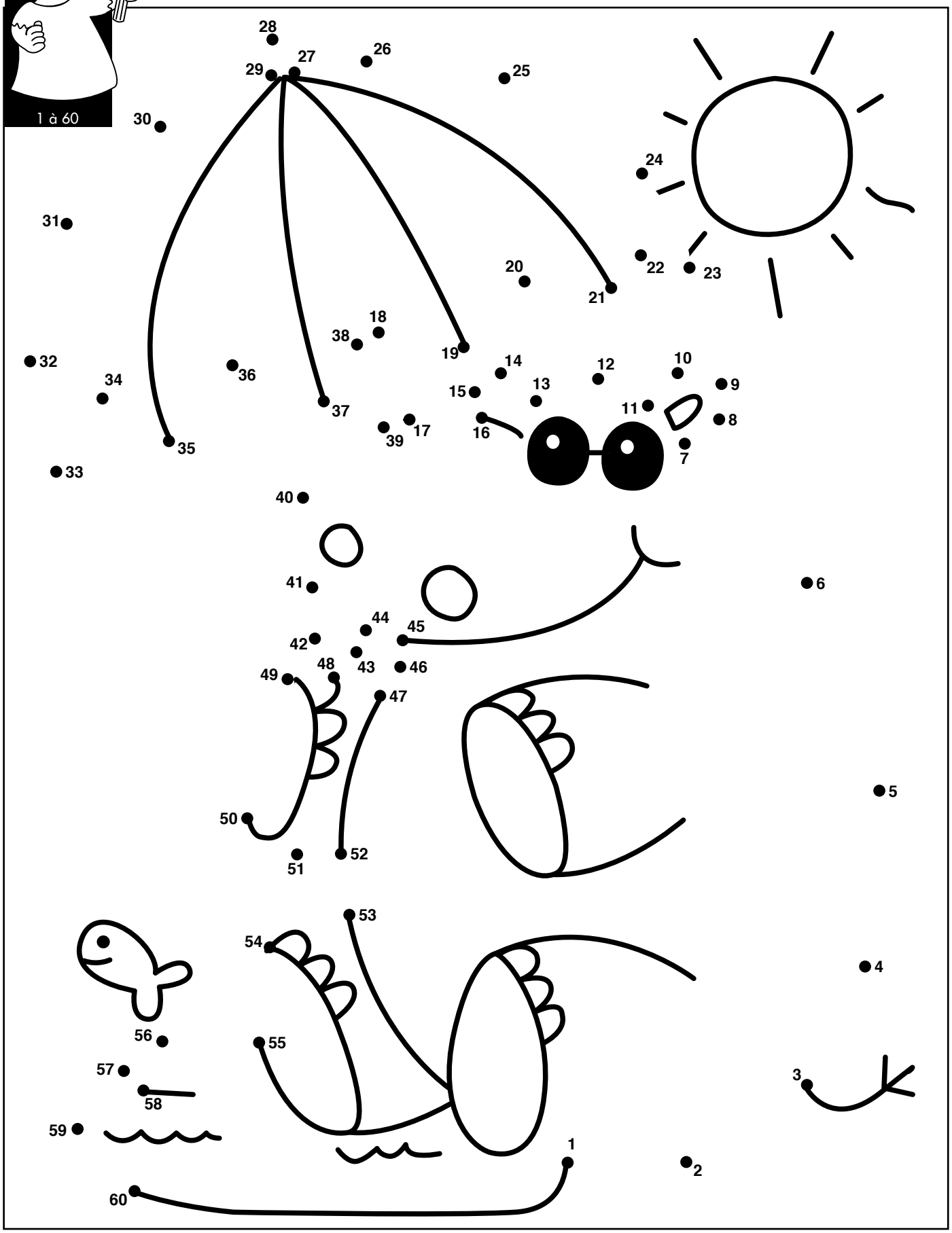

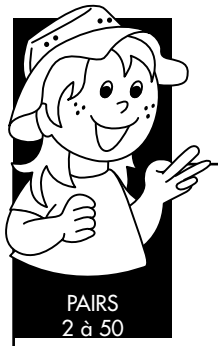

Complète l'image en reliant les nombres de 1 à 60.

Attention au gros minet !

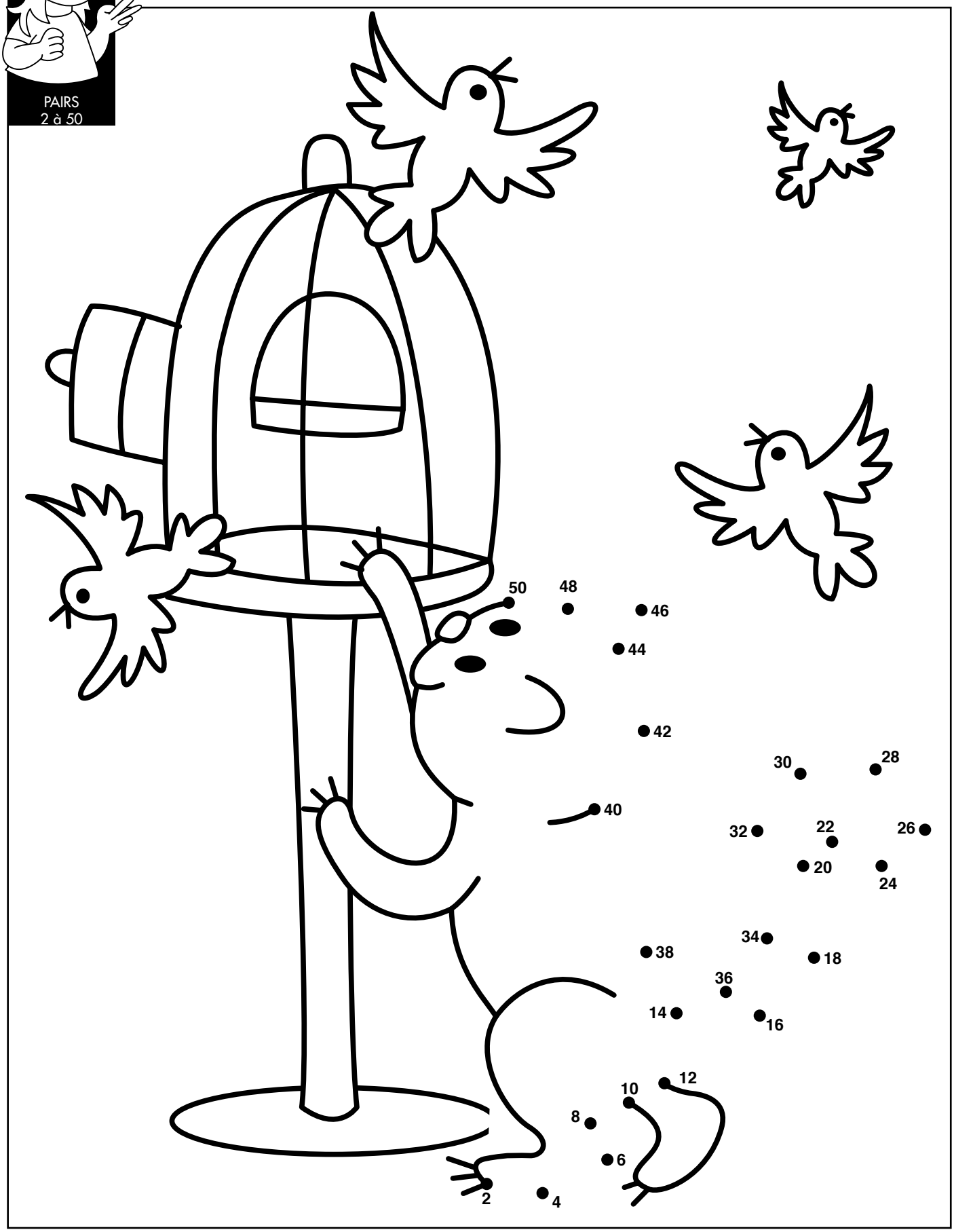

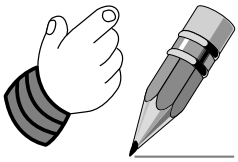

Complète la scène en reliant les nombres pairs de 2 à 50.

Compte les objets de chaque ensemble.

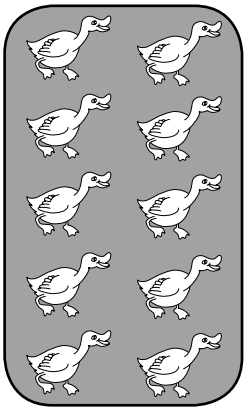

Trace le nombre en suivant le pointillé.
Ensuite, écris-le sur la ligne.

10

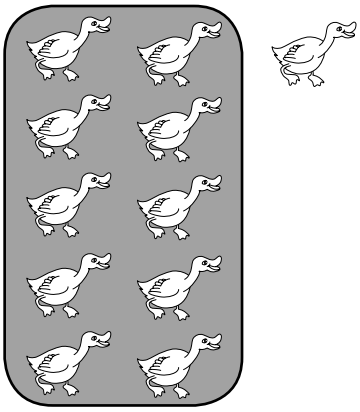

11

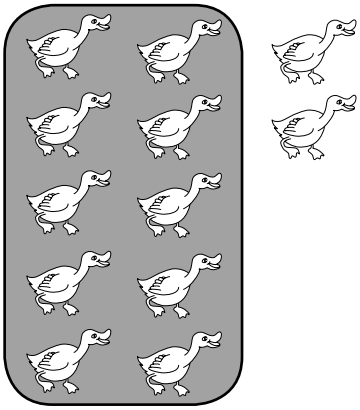

12

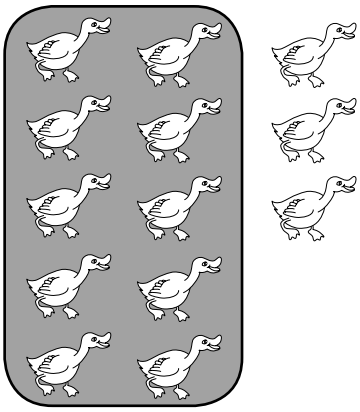

13

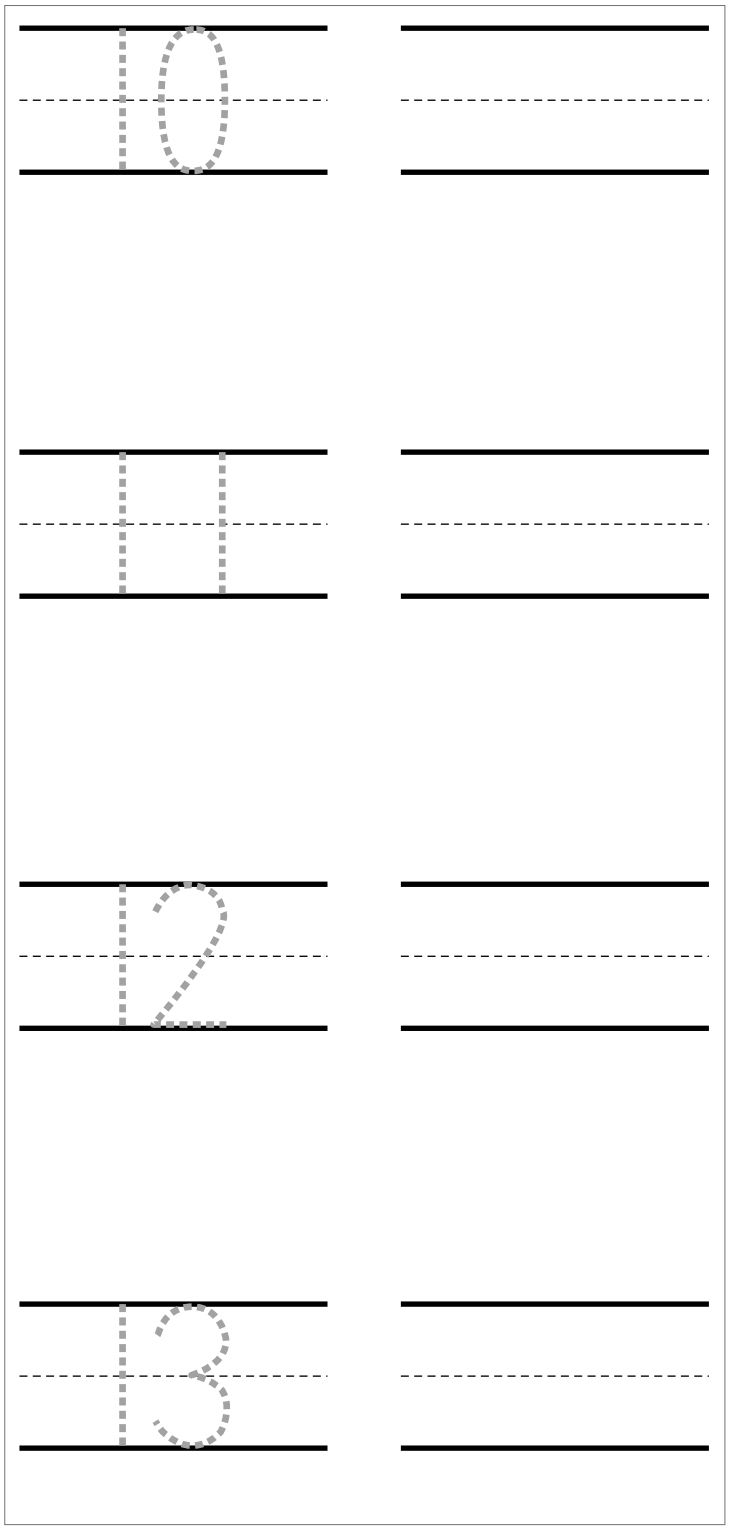

Objectifs : compter, reconnaître et écrire les nombres de 10 à 13.

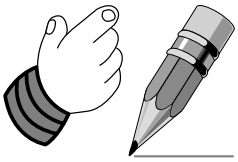

Compte les objets de chaque rangée.
Ensuite, écris le nombre dans la case de gauche.

Combien en tout ?

1 2 3 4 5 6 7 8 9 10

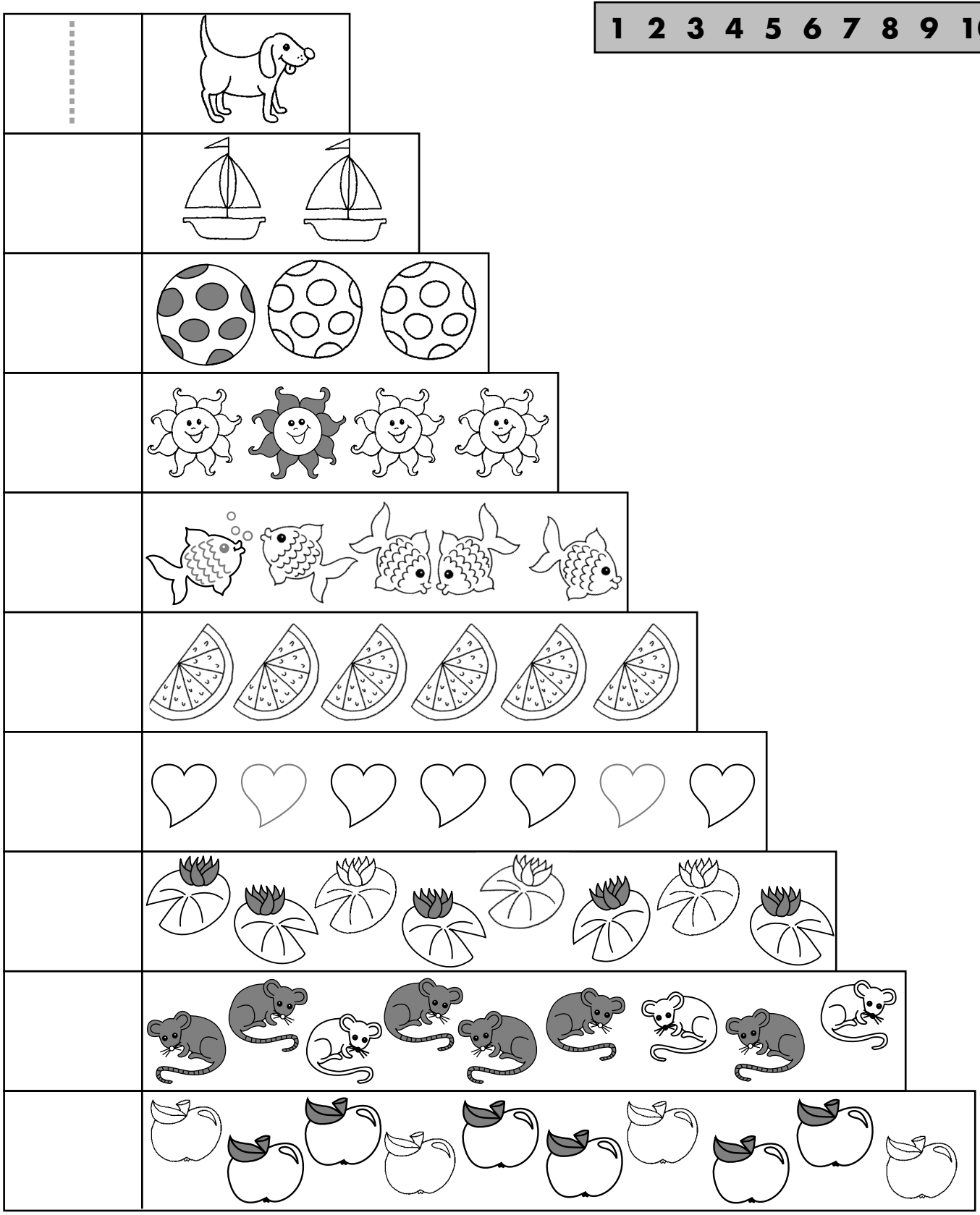

Objectifs : compter, reconnaître et écrire les nombres de 1 à 10.

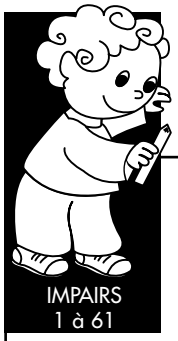

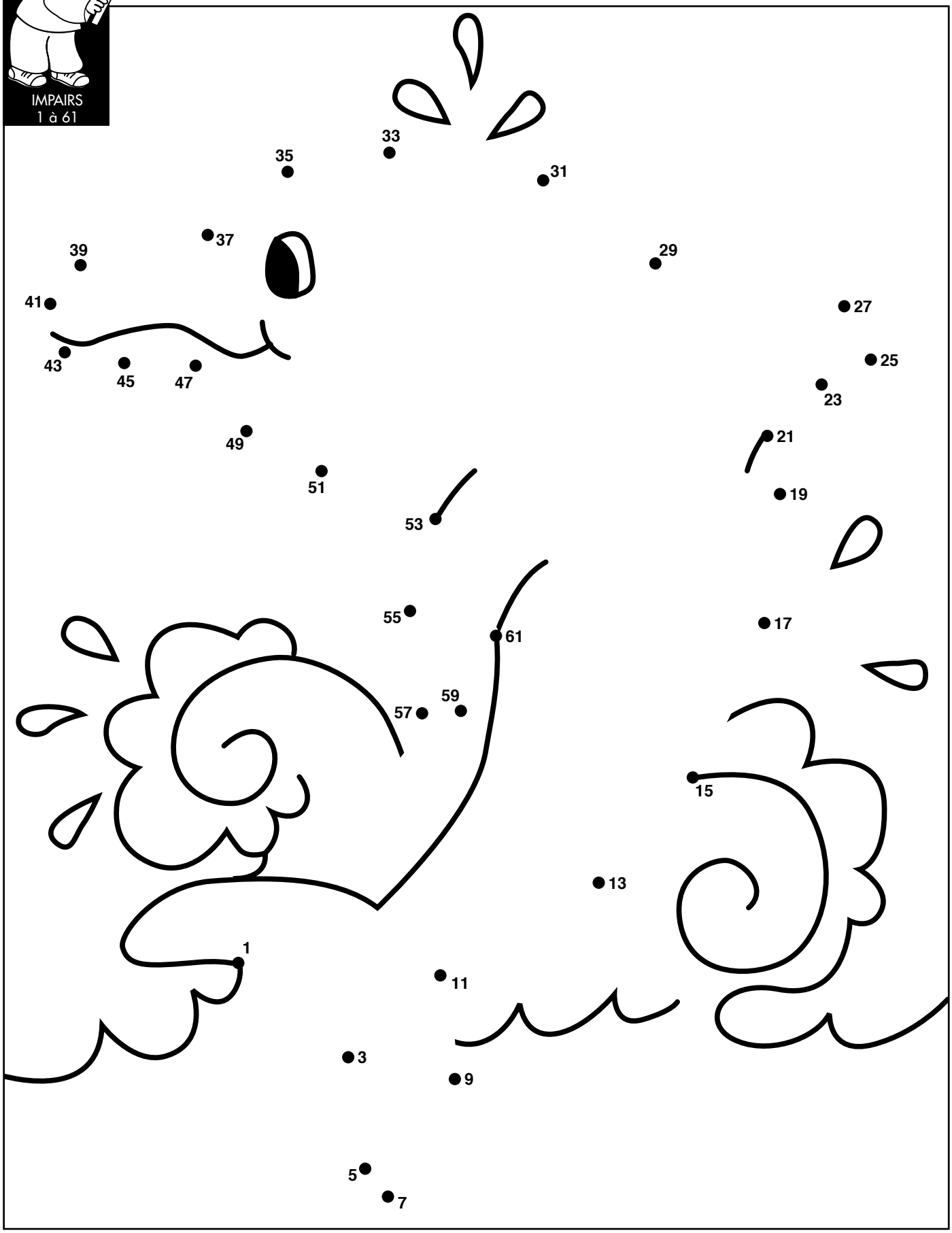

Qui s'amuse à sauter dans l'eau ?
Découvre-le en reliant les nombres impairs de 1 à 61.